Name _____ Date _____

Mr. Schlansky Geometry

How to Prove Parallelograms?!

Mark the five ways to prove parallelograms, 2 ways to prove rectangles, 3 ways to prove rhombuses, and write the property next to it.

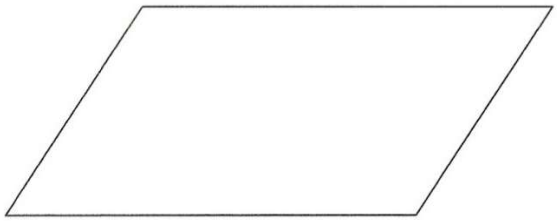

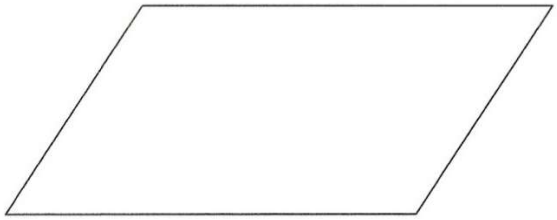

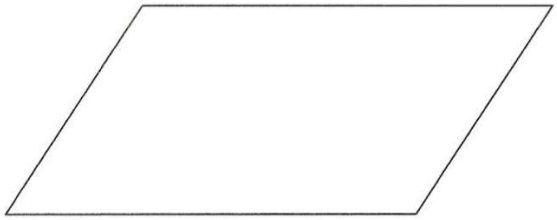

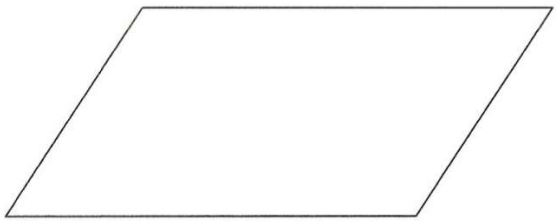

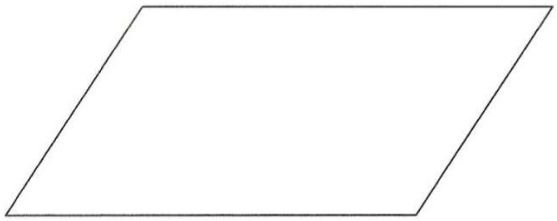

Distance Formula **Slope Formula** **Midpoint Formula**

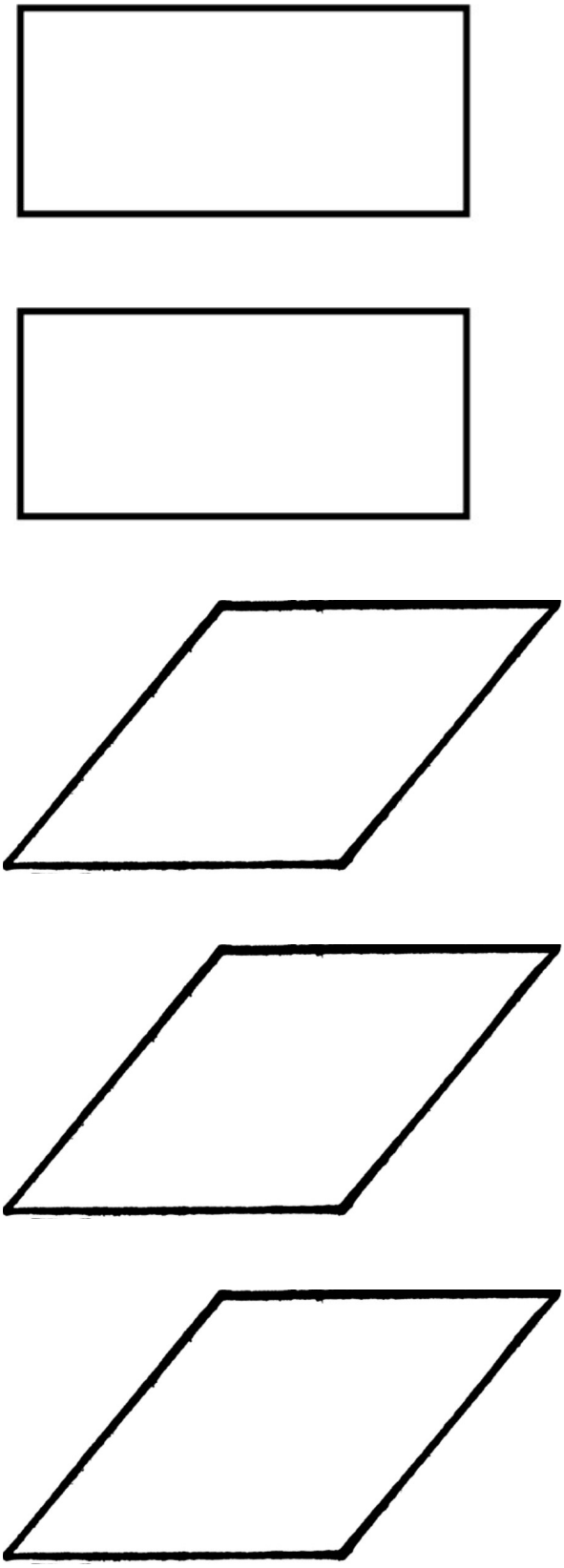

How do you prove a square?