Name_____ Date_____
Mr. Schlansky Geometry

Graphing Straight Lines

Graph the following equations on the axes provided

1. y = 4

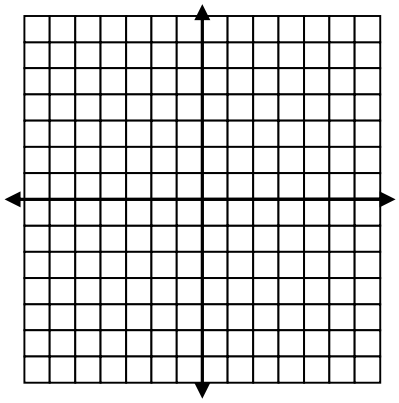

2. x = 4

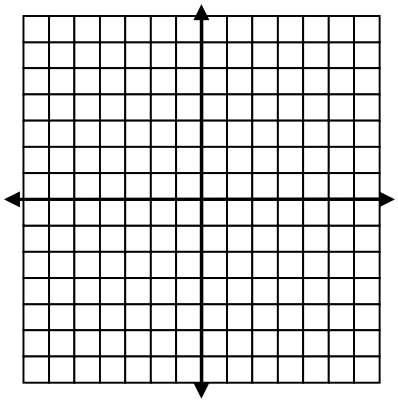

3. y = -2

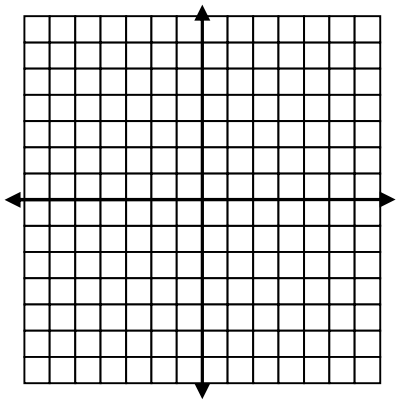

4. x = -5

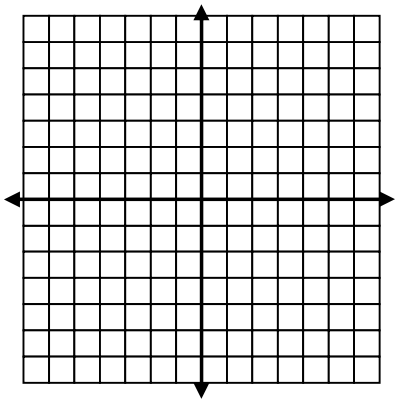

5. x = 2

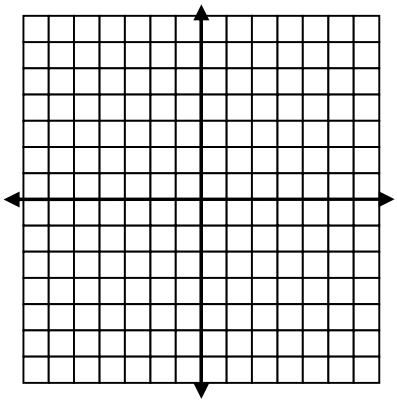

6. y = -1

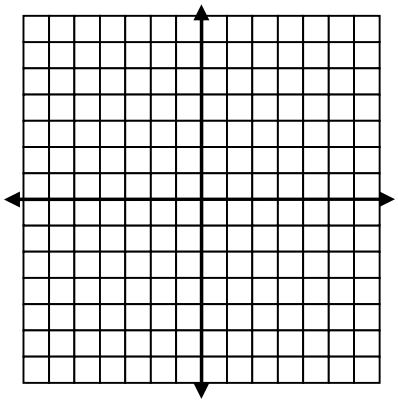